Unit 1

Revenue
Cáin agus Custaim na hÉireann
Irish Tax and Customs

Overview of Taxes

Student Activity Worksheet 1

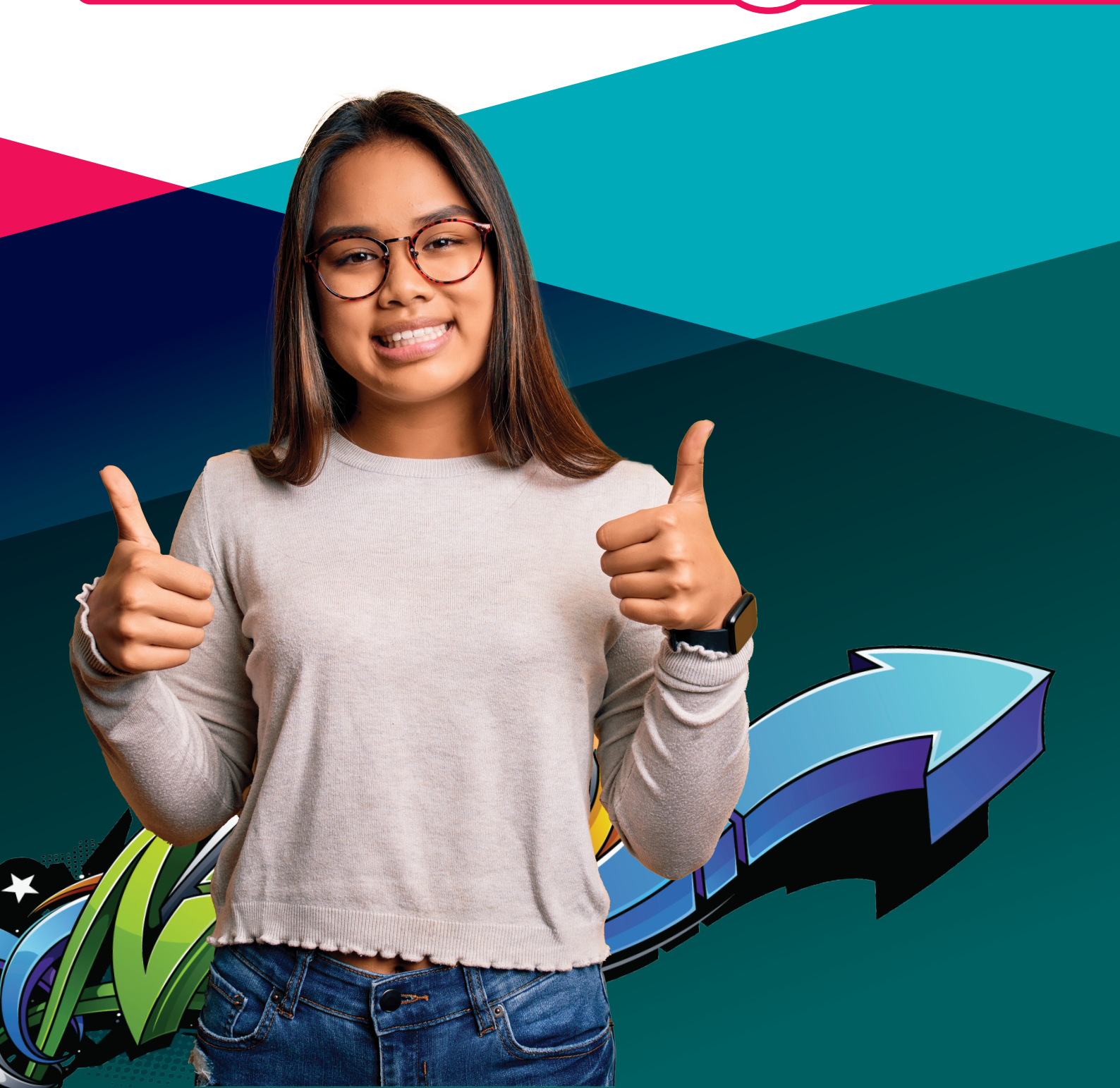

Activity 1

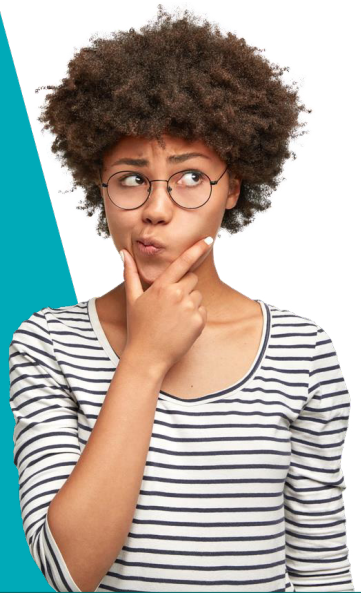

Activity 1

What is taxation?

Revenue
Cáin agus Custaim na hÉireann
Irish Tax and Customs

4

Activity 2

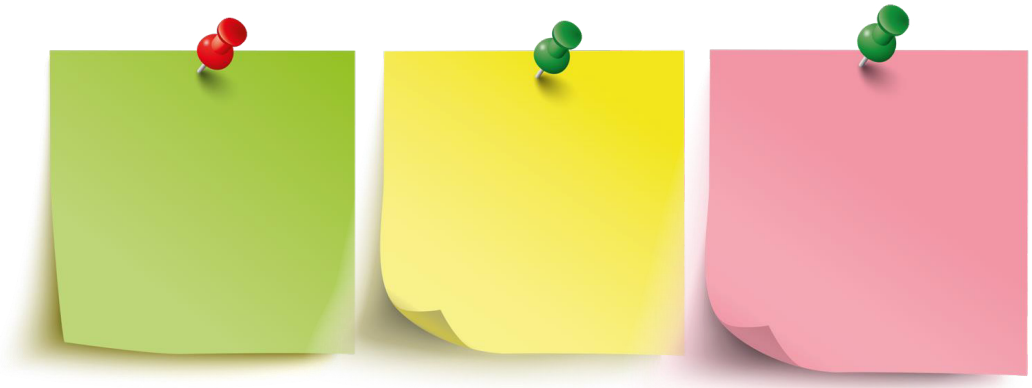

Activity 2

What is the purpose of taxation?

Revenue
Cáin agus Custaim na hÉireann
Irish Tax and Customs

6

Activity 3

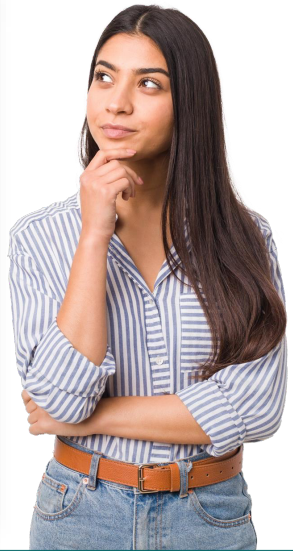

Activity 3

Identify sources of income for the Irish government

Revenue
Cáin agus Custaim na hÉireann
Irish Tax and Customs

Taxation	Other Sources

15

Activity 4

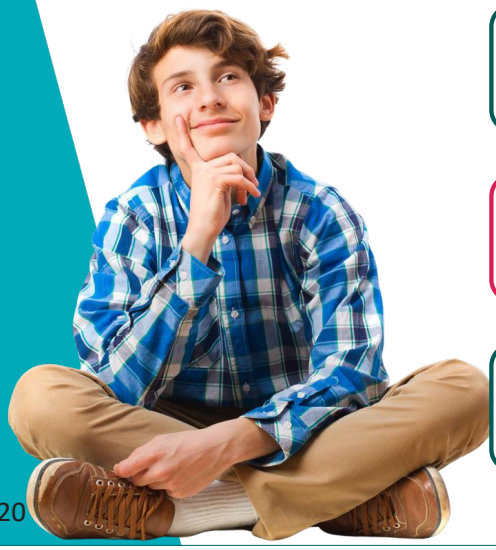

Activity 4

On what does the government spend its income?

Revenue
Cáin agus Custaim na hÉireann
Irish Tax and Customs

20

Activity 5

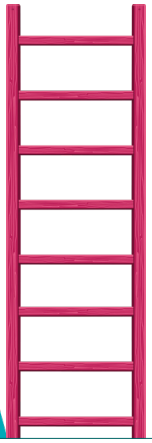

Activity 5

On what does the government spend its income?

Revenue
Cáin agus Custaim na hÉireann
Irish Tax and Customs

In 2023 government expenditure is expected to be €103.5 billion. Working in pairs / groups use a ranking ladder to rank the areas of expenditure shown below, from the most to least important. Discuss the reasons for your ranking decisions. Once you have done this, decide how much money you will allocate to each area.

1. _____
2. _____
3. _____
4. _____
5. _____
6. _____
7. _____
8. _____

Social Protection	Health	Education	Justice
Agriculture	Debt Servicing & EU Payments	Transport	Other – Government Department Expenditure